Calculate the Cost

The following worksheets give you the amounts that each person/organisation receives from the price of particular items. Calculate the total cost of each item and put in the box at the bottom of each page.

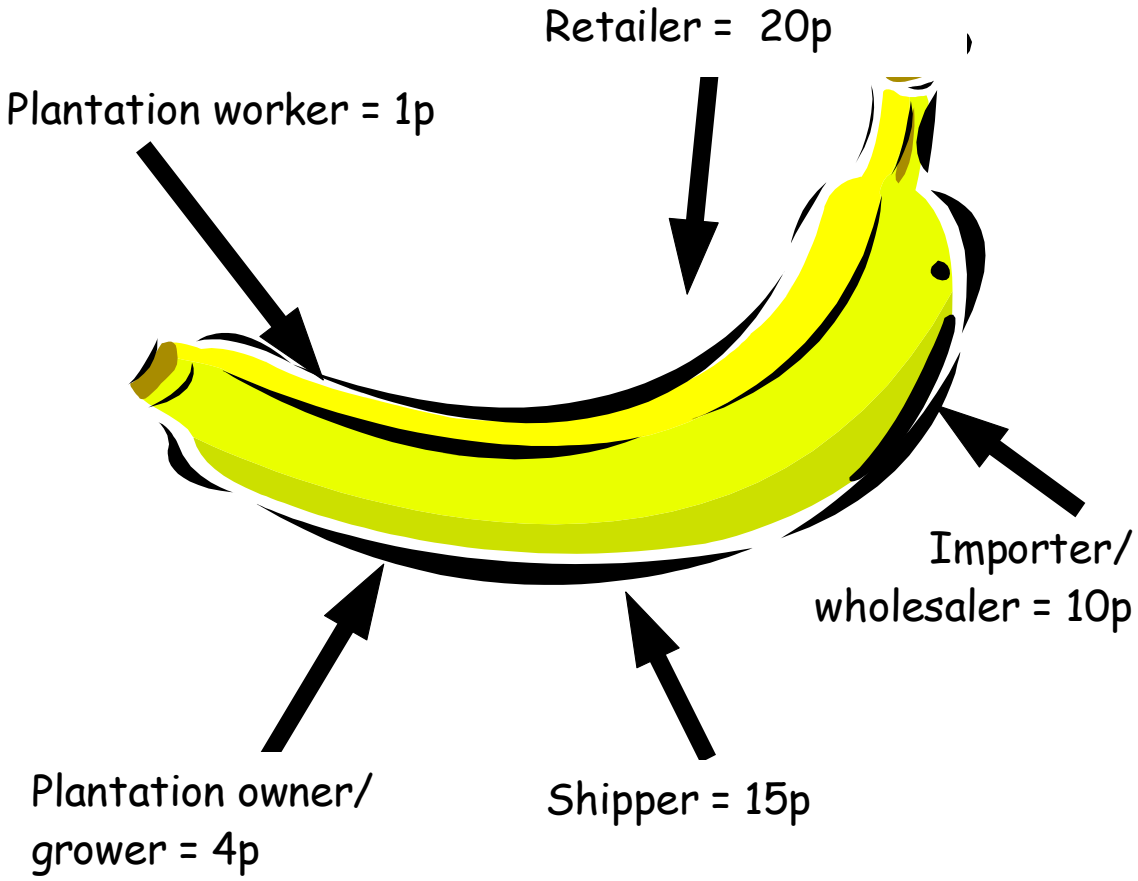

Calculate the cost of the banana using the sums of money below

Add these sums of money together to get your answer

Source: Go Bananas – Oxfam. Figures have been rounded to the nearest whole pence.

Lancashire Global Education Centre
This worksheet has been produced as part of the Global Skills Project
© LGEC

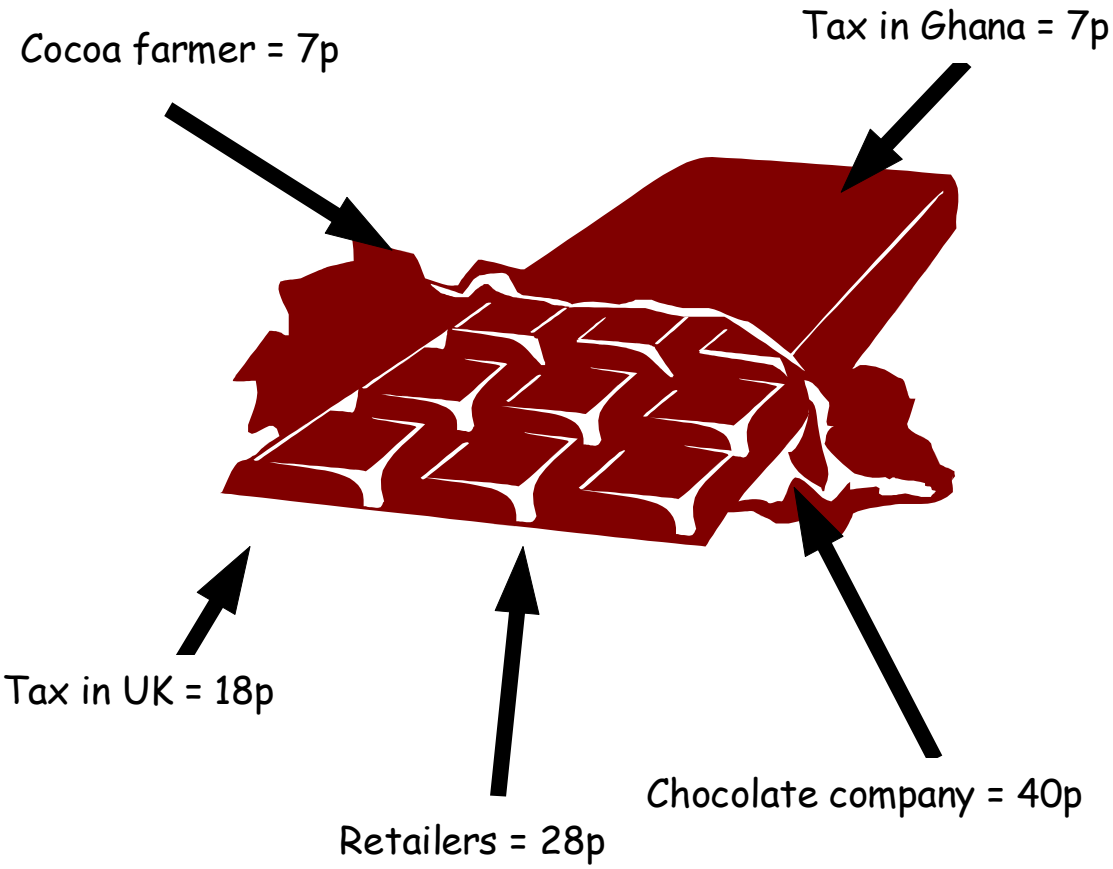

Calculate the cost of this chocolate bar using the sums of money below

Add these sums of money together to get your answer

Source: Oxfam's Cool Planet website Figures have been rounded to the nearest whole pence.

This worksheet has been produced as part of the Global Skills Project
© LGEC

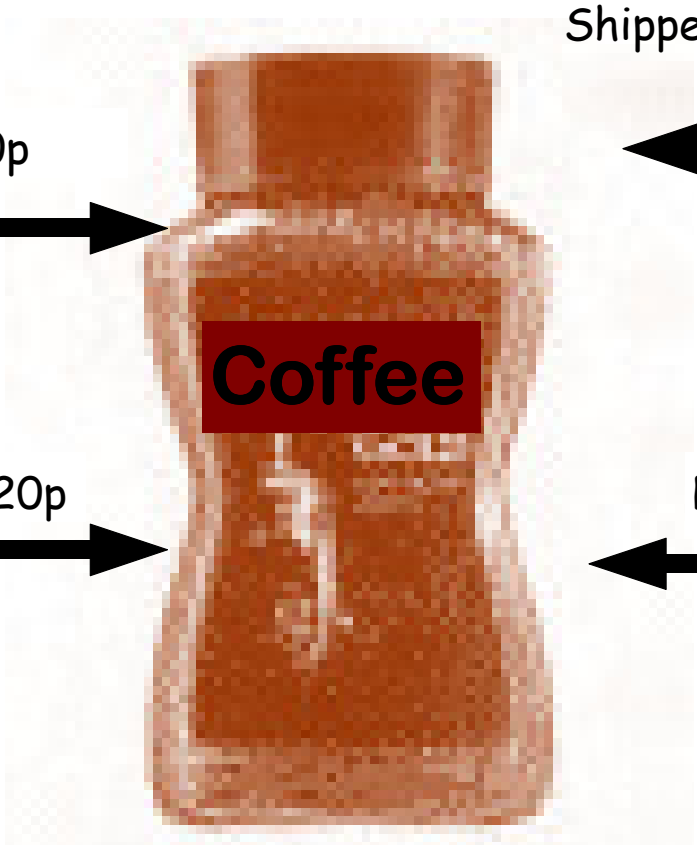

Calculate the cost of this coffee using the sums of money below

Shippers & Roasters = £1.10

Growers = 20p

Exporters = 20p

Retailers = 50p

Add these sums of money together to get your answer

Source: The Coffee Chain Game (Oxfam) Figures have been rounded to the nearest whole pence.

This worksheet has been produced as part of the Global Skills Project
© LGEC

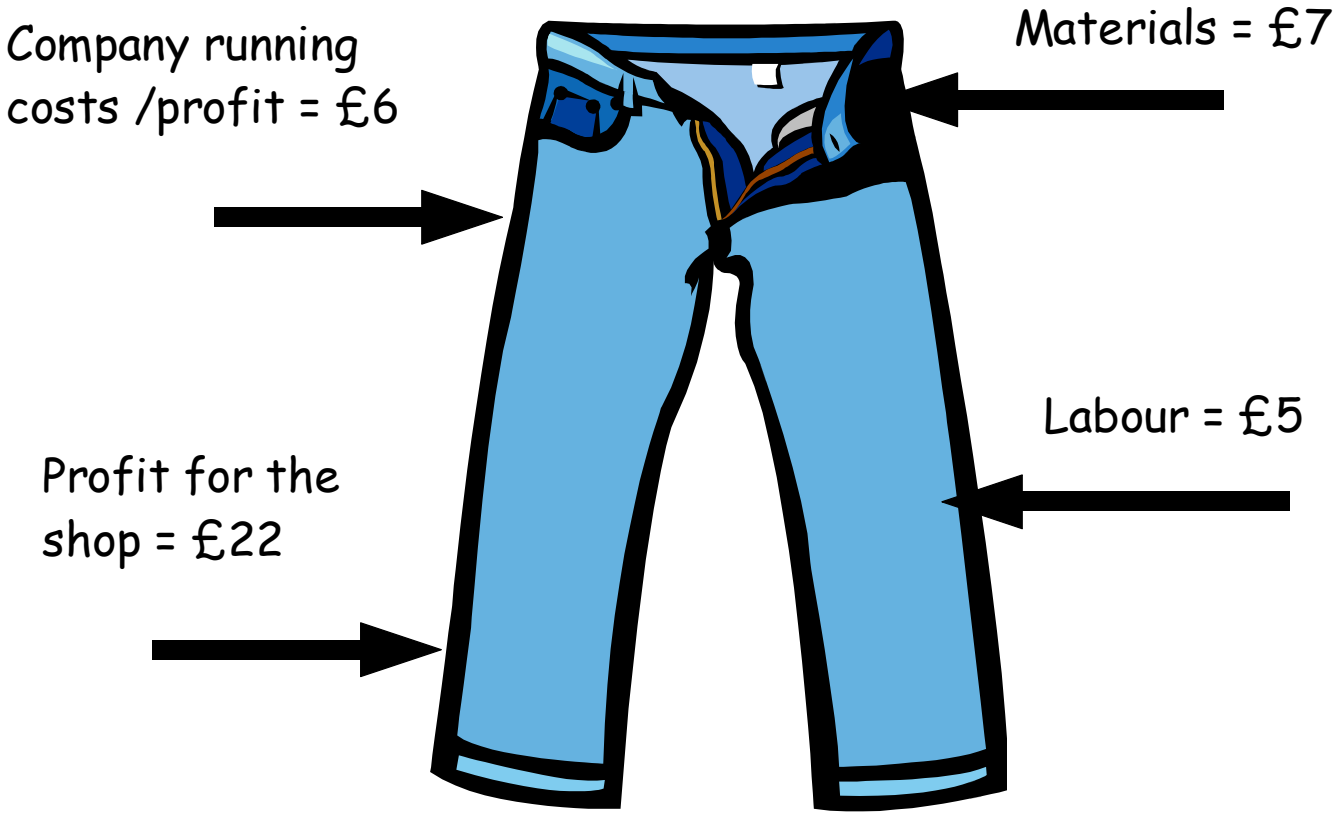

Calculate the cost of these jeans using the sums of money below

Add these sums of money together to get your answer

Source: New Internationalist Magazine 322. www.newint.org –
Figures have been rounded to the nearest whole pound.

This worksheet has been produced as part of the Global Skills Project
© LGEC

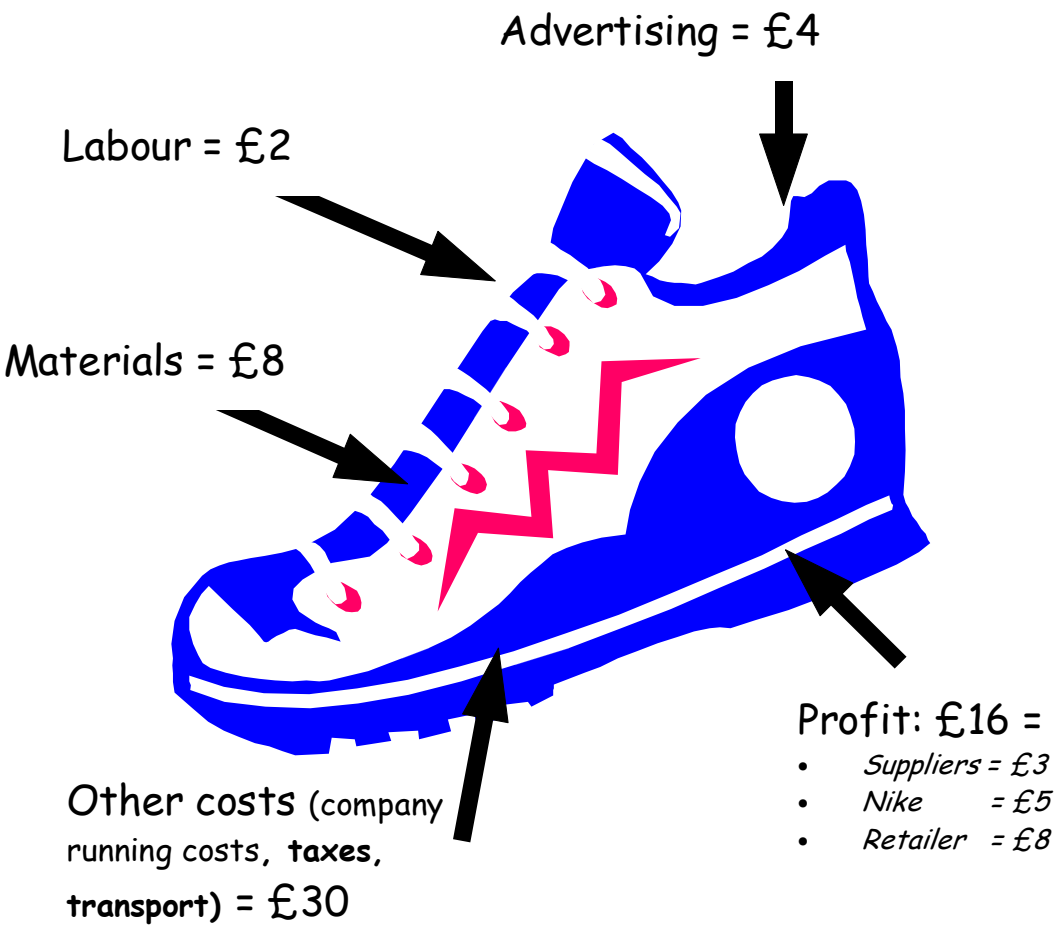

Calculate the cost of pair of famous brand trainers using the sums of money below

Add these sums of money together to get your answer

Source: Just Biz website "Exposed" www.jusbiz.org/resources/Exposed.html
Figures have been rounded to the nearest whole pound

Lancashire Global Education Centre
This worksheet has been produced as part of the Global Skills Project
© LGEC